MINISTRY OF EDUCATION, SINGAPORE
in collaboration with
CAMBRIDGE ASSESSMENT INTERNATIONAL EDUCATION
General Certificate of Education Normal (Academic) Level

HUMANITIES 2125/02

Paper 2 Geography

For examination from 2024

SPECIMEN INSERT

1 hour 45 minutes

READ THESE INSTRUCTIONS FIRST

This insert contains additional resources referred to in the questions.

This document consists of **7** printed pages and **1** blank page.

Singapore Examinations and Assessment Board

Cambridge Assessment International Education

© UCLES & MOE 2022

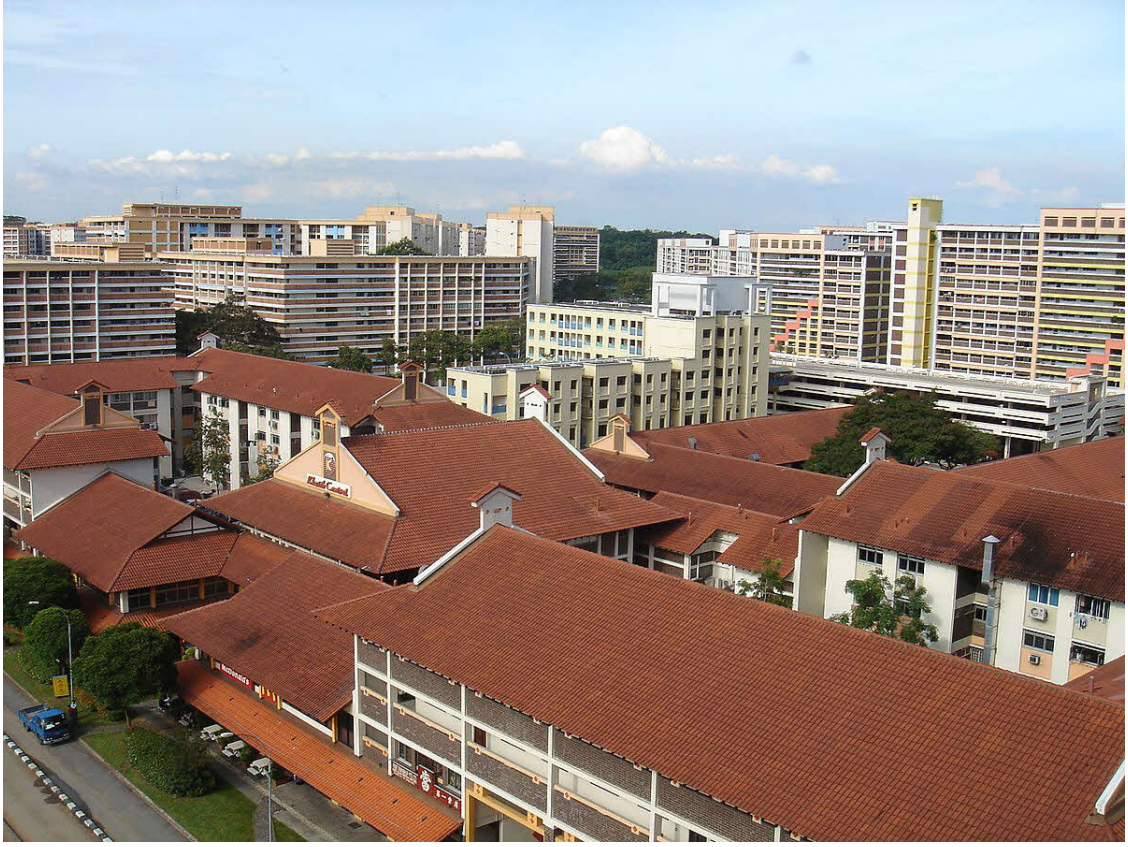

Fig. 1.4 for Question 1

A neighbourhood in Singapore (built in the 1980's)

Fig. 1.5 for Question 1

A neighbourhood in Singapore (built in the 2010's)

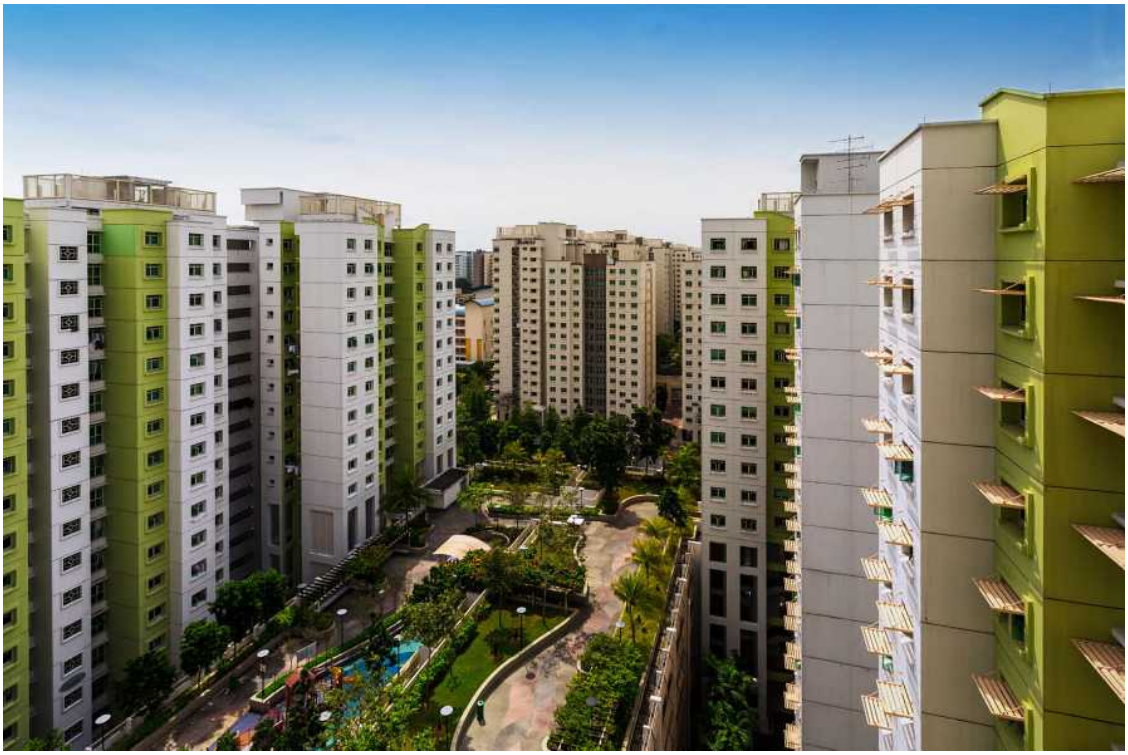

© UCLES & MOE 2022

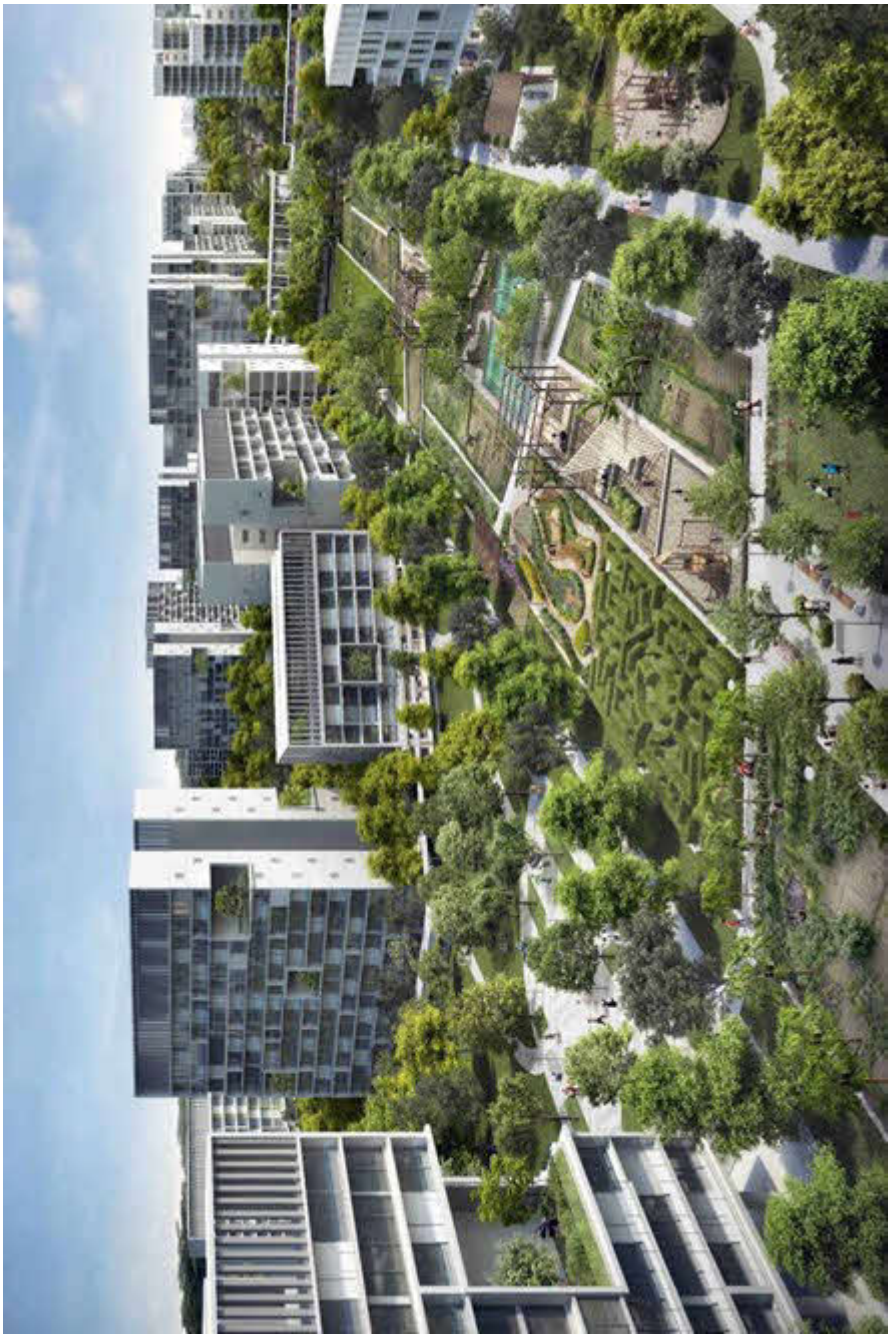

Fig. 1.6 for Question 1

An image of part of a plan for a new town in Singapore

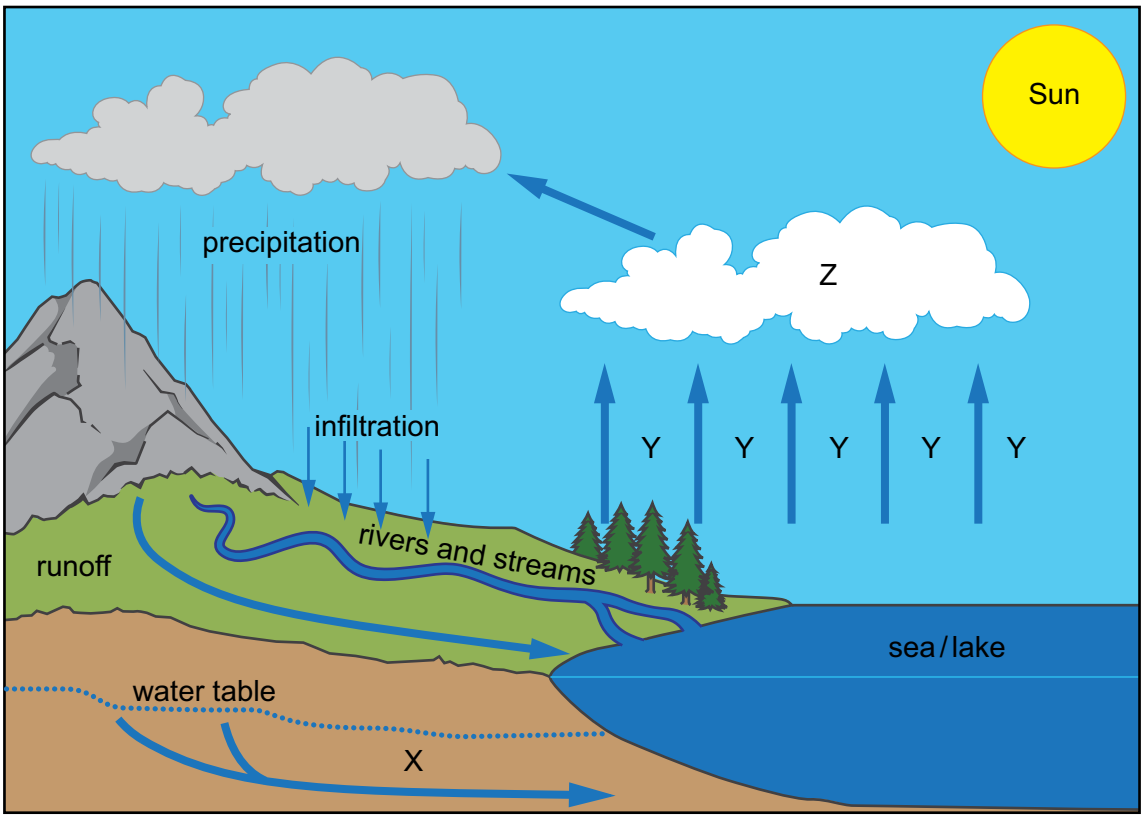

Fig 2.1 for Question 2

The water cycle

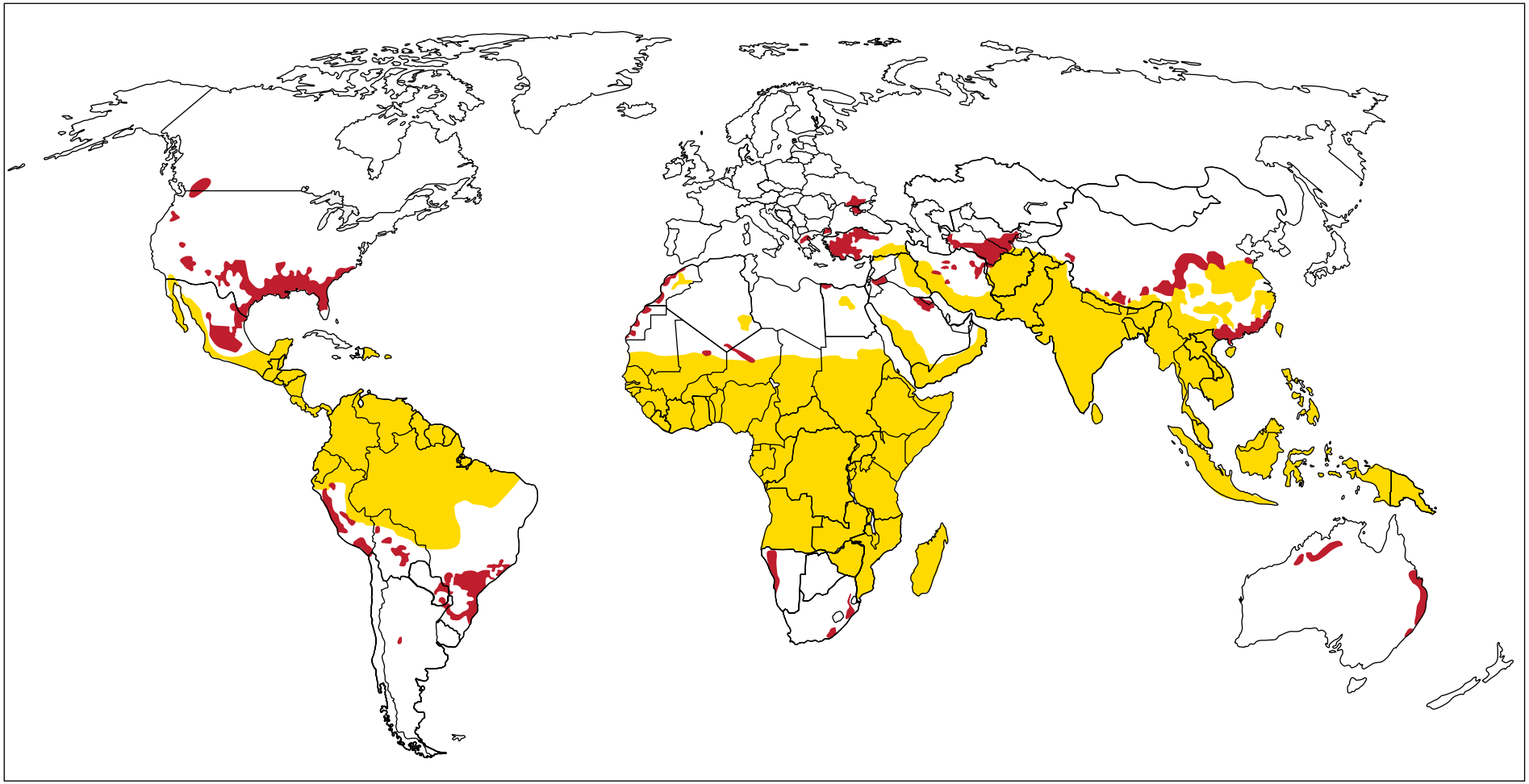

Fig. 2.4 for Question 2

Possible extension in the distribution of malaria by 2050 as a result of climate change

Key

- Current distribution
- Possible extended distribution by 2050

© UCLES & MOE 2022

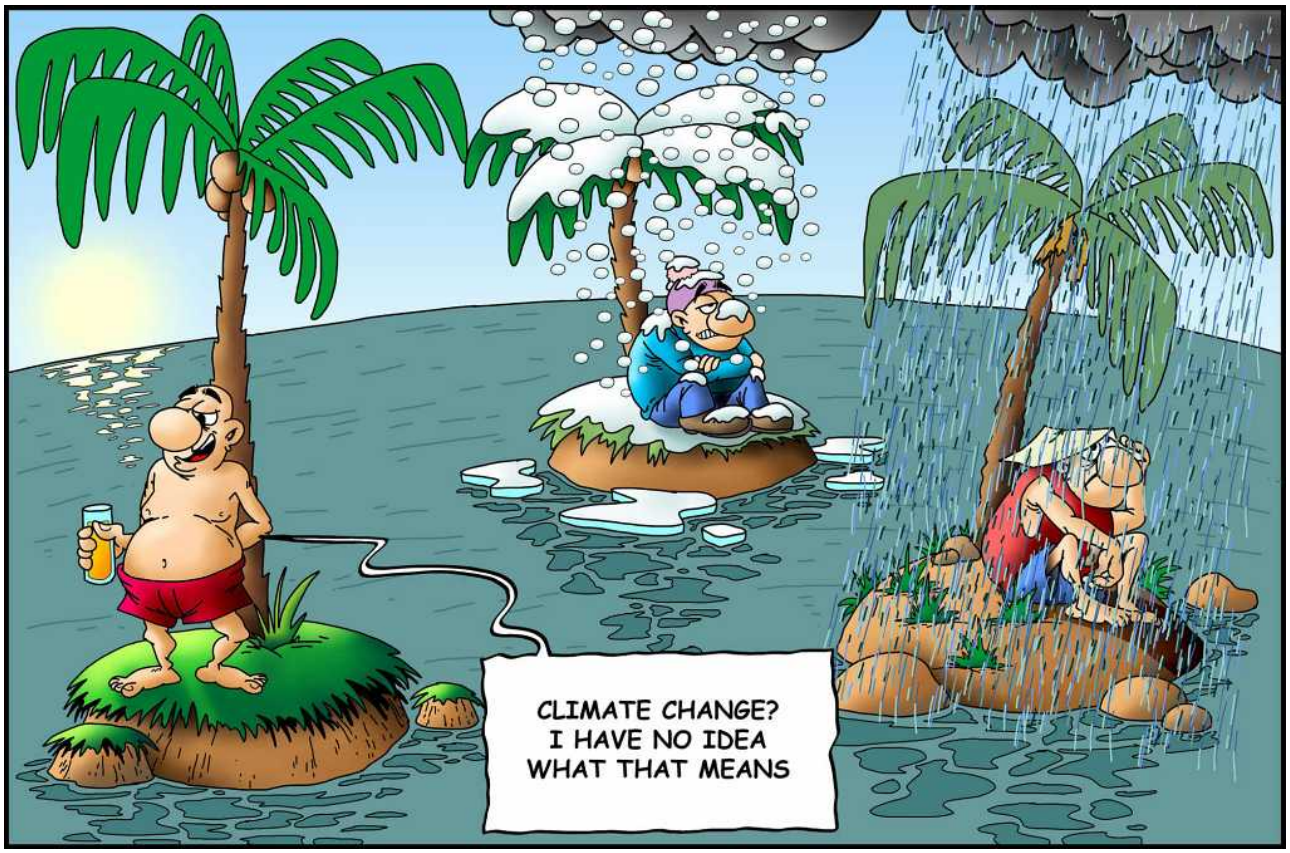

Fig. 2.5 for Question 2

A cartoon showing the impacts of climate change

© UCLES & MOE 2022

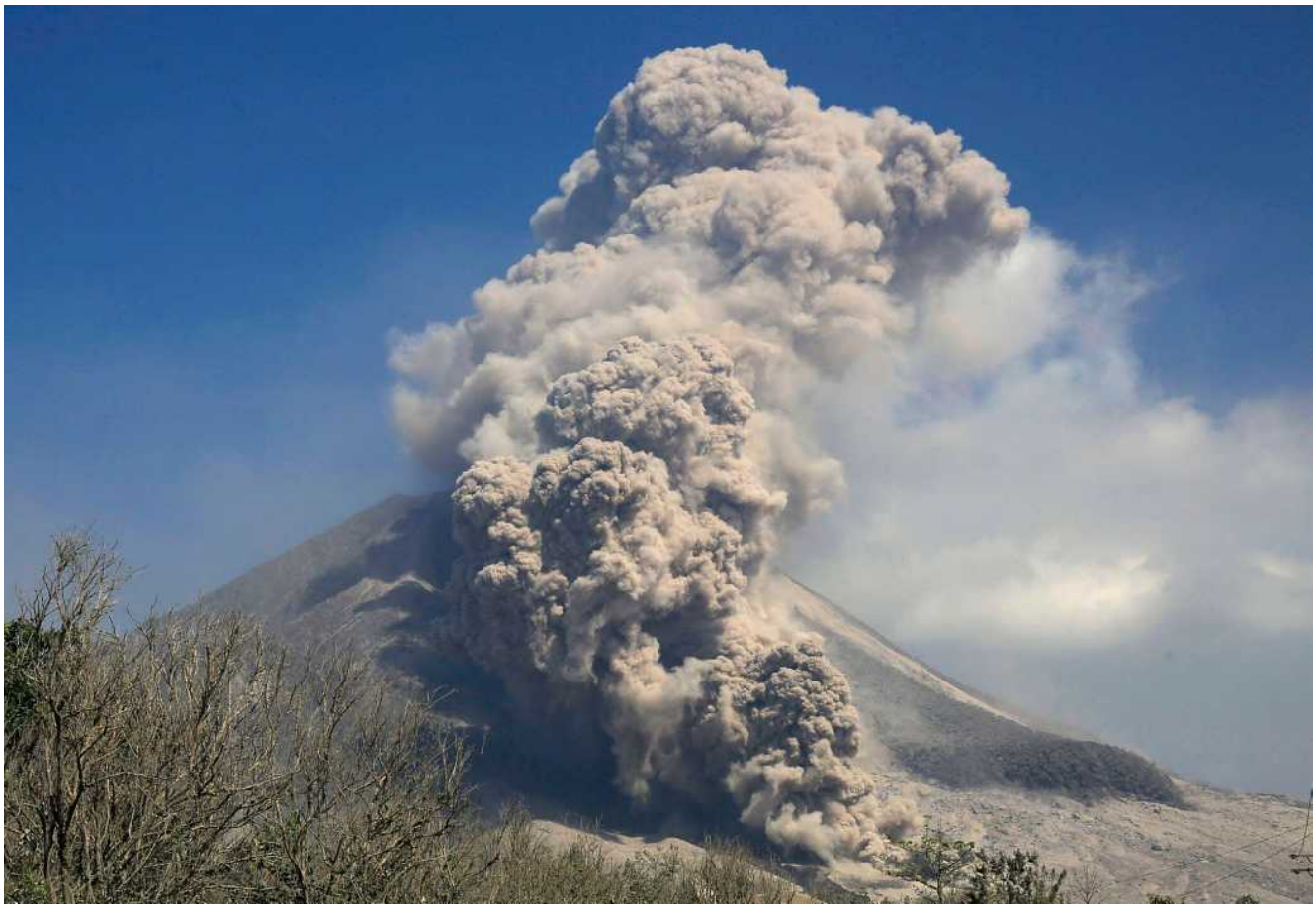

Fig. 3.3 for Question 3

An eruption from Mount Sinabung, Indonesia

BLANK PAGE

Copyright Acknowledgements:

Question 1 Fig. 1.1	© *Study on land use characteristics of rail transit TOD sites in new towns—taking Singapore as an example*; Shaofei Niu, Ang Hu, Zhongwei Shen, S.s. Y Lau, Xiaoyu Gan; Creatvie Commons Attibution 4.0 International; https://creativecommons.org/licenses/by/4.0/
Question 1 Fig. 1.4	© *HDB Estate at Khatib, Singapore*; mailer_diablo; Creative Commons Attribution-Share Alike 3.0; https://creativecommons.org/licenses/by-sa/3.0
Question 1 Fig. 1.5	© Ref: GYR0WM; YAY Media AS / Alamy Stock Photo; *residential estate*; www.alamy.com
Question 1 Fig. 1.6	© https://sublimemagazine.com/the-forest-town
Question 2 Fig. 2.2	© https://images.climate-data.org/location/4235/climate-graph.png; Attribution-NonCommercial 4.0 International (CC BY-NC 4.0); https://creativecommons.org/licenses/by-nc/4.0/
Question 2 Fig. 2.3	© https://skepticalscience.com/graphics/temp_vs_solar_med.jpg; Skeptical Science
Question 2 Fig. 2.4	© *Climate Change and Vector-Borne Disease*; Hugo Ahlenius; https://www.grida.no/resources/7718; CC 3.0; https://creativecommons.org/licenses/by-nc-sa/3.0/
Question 2 Fig. 2.5	© Ref 704548498; Tote; *Climate Change Cartoon series / Do you know what does Climate Change*; www.shutterstock.com
Question 3 Fig. 3.1	© Adapted; *The ring of active volcanoes, volcanic arcs, and tectonic plate boundaries that frame the Pacific Ocean*; Encyclopedia Britannica; https://www.britannica.com/place/Ring-of-Fire
Question 3 Fig. 3.2	© Adapted: *Magnetic Evidence for Seafloor Spreading*; https://k12.libretexts.org/Bookshelves/Science_and_Technology/Earth_Science/05%3A_Plate_Tectonics/5.05%3A_Magnetic_Evidence_for_Seafloor_Spreading
Question 3 Fig. 3.3	© Ref: 2E5WK6M; REUTERS / Alamy Stock Photo; *An eruption from Mount Sinabung is seen from Beras Tepu village in Karo district, Indonesia's North Sumatra province February 7, 2014*; www.alamy.com
Question 3 Fig. 3.4	© Adapted: Swastik Nath; *Analyzing earthquakes in USA to determine the possibly risky to quakes hotels*; https://towardsdatascience.com/analyzing-the-earthquakes-in-usa-to-determine-the-possibly-risky-to-quakes-hotels-2a9ff162e747

Permission to reproduce items where third-party owned material protected by copyright is included has been sought and cleared where possible. Every reasonable effort has been made by the publisher (UCLES) to trace copyright holders, but if any items requiring clearance have unwittingly been included, the publisher will be pleased to make amends at the earliest possible opportunity.

Cambridge Assessment International Education is part of Cambridge Assessment. Cambridge Assessment is the brand name of the University of Cambridge Local Examinations Syndicate (UCLES), which is a department of the University of Cambridge.

© UCLES & MOE 2022